Bisecting angles.

Date: **Name:**

http://www.learnersgrid.com

Use a compass and straight edge only to bisect each indicated angle below. Leave all your construction lines!

1.

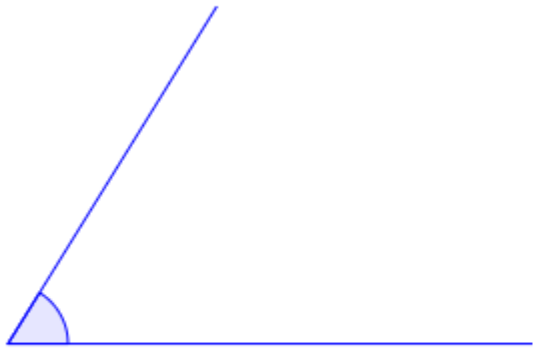

2.

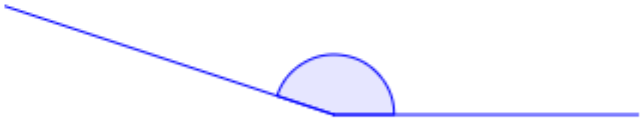

3.

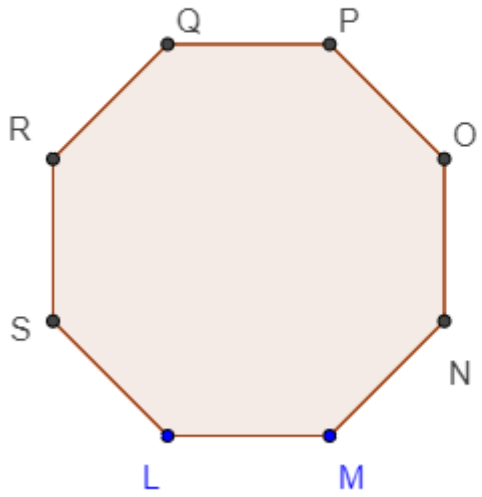

Construct bisectors for any two angles so that the bisectors intersect in the centre of the shape

4.

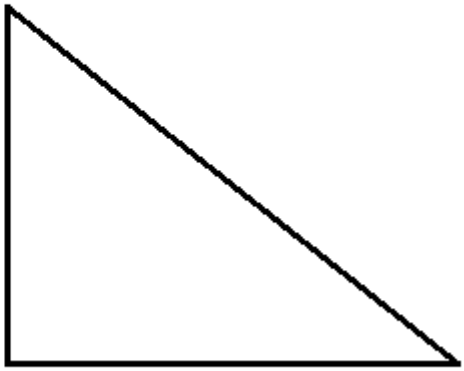

Construct bisectors for any two angles so that the bisectors intersect in the centre of the shape

Bisecting angles.

Date: **Name:** SOLUTIONS

http://www.learnersgrid.com

Use a compass and straight edge only to bisect each indicated angle below. Leave all your construction lines!

1.

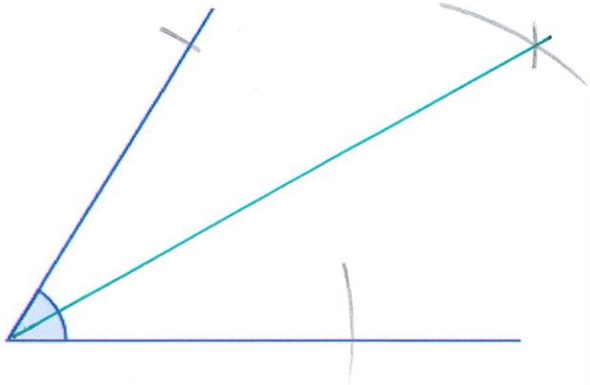

2.

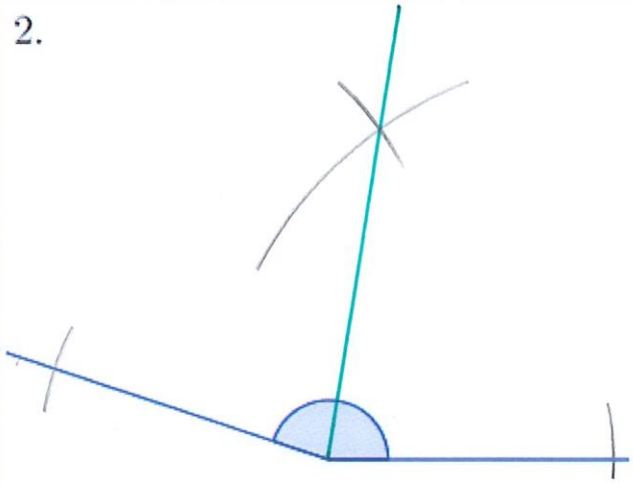

3.

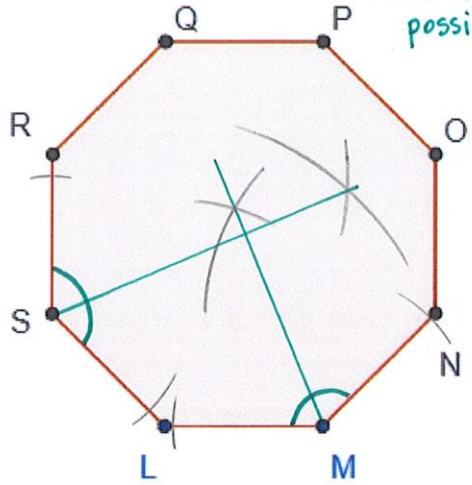

Construct bisectors for any two angles so that the bisectors intersect in the centre of the shape

Other solutions possible.

4.

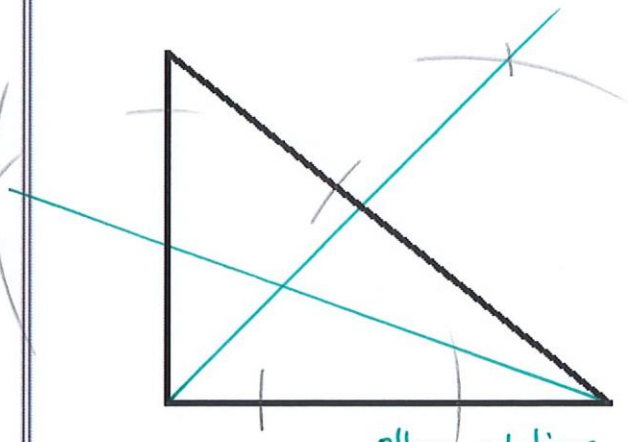

Construct bisectors for any two angles

Other solutions possible