Perpendicular Bisectors

Date: **Name:**

Using a compass and straight edge only, construct perpendicular bisectors for each line segment below. Leave all construction lines!

http://www.learnersgrid.com

[1]

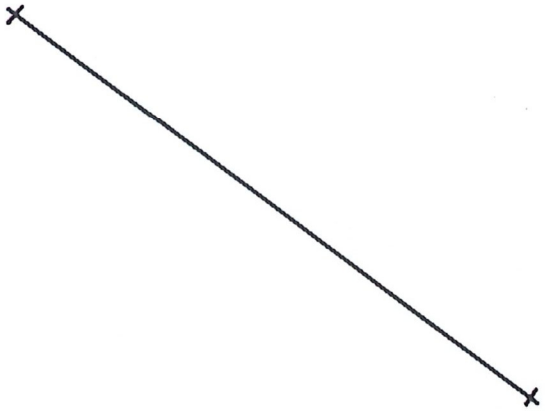

[2]

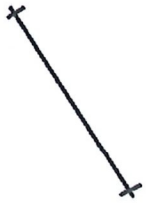

[3]

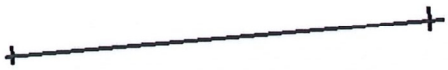

[4]

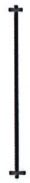

[5]

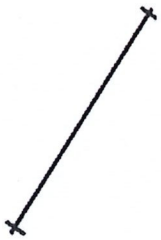

[6]

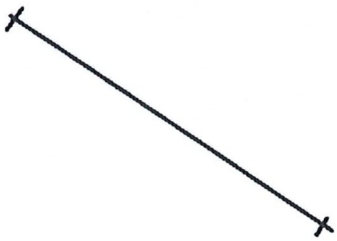

Perpendicular Bisectors

Date: **Name:**

Using a compass and straight edge only, construct perpendicular bisectors for each line segment below. Leave all construction lines!

http://www.learnersgrid.com

SOLUTIONS

[1]

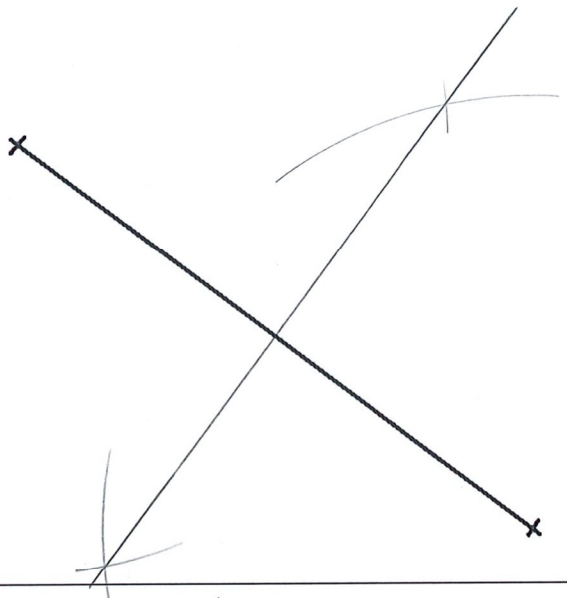

[2]

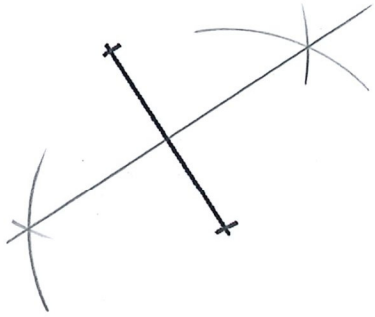

[3]

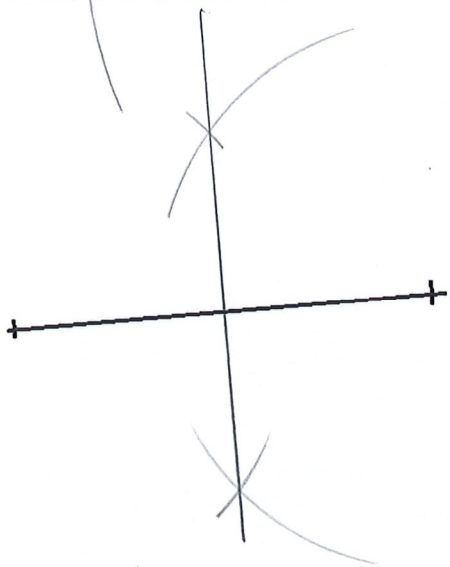

[4]

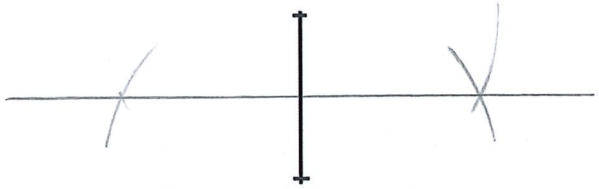

[5]

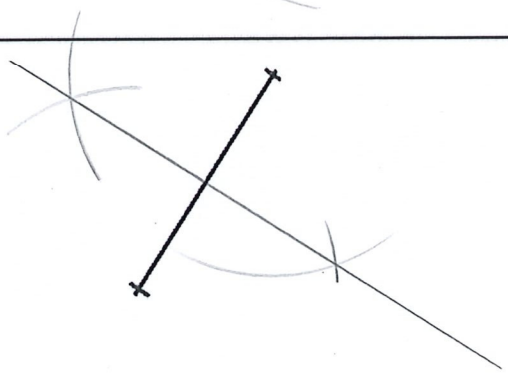

[6]

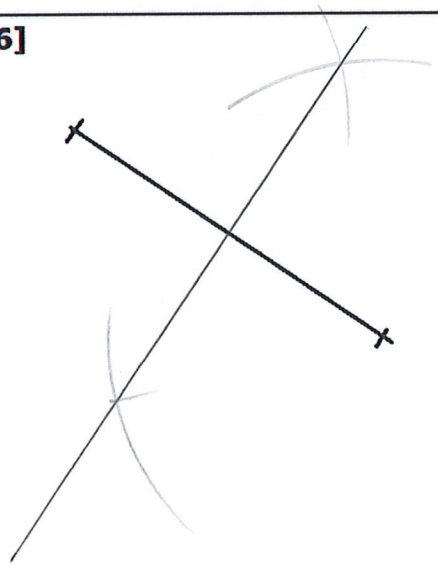