Give the percentage of each grid that is shaded yellow. Date: Name:

Give the percentage of each grid that is shaded yellow. *http://www.learnersgrid.com*

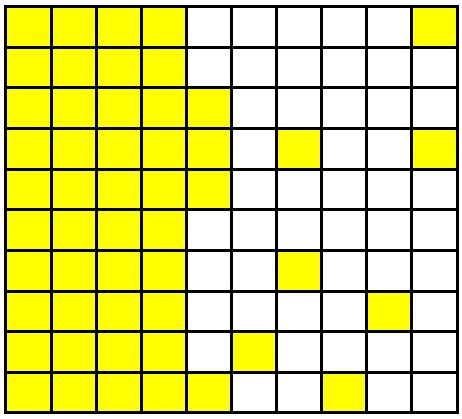

Card J

Card J	answer	=	%

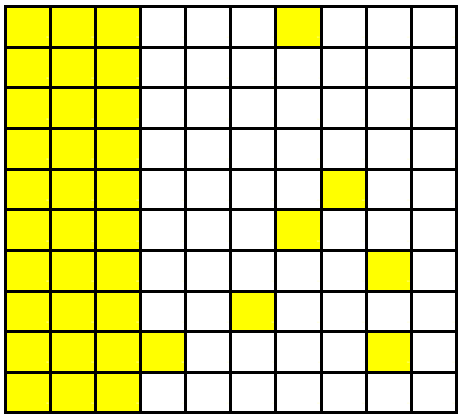

Card K

Card K	answer	=	%

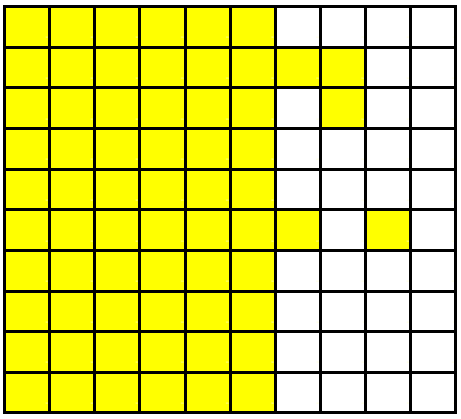

Card L

Card L	answer	=	%

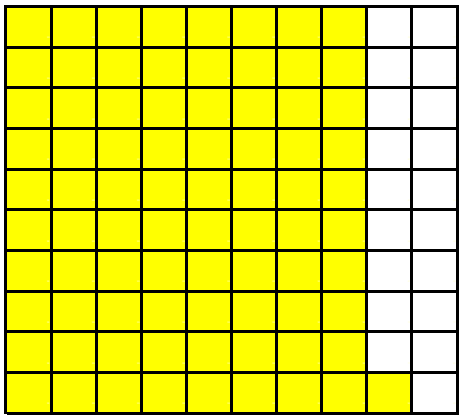

Card M

Card M	answer	=	%

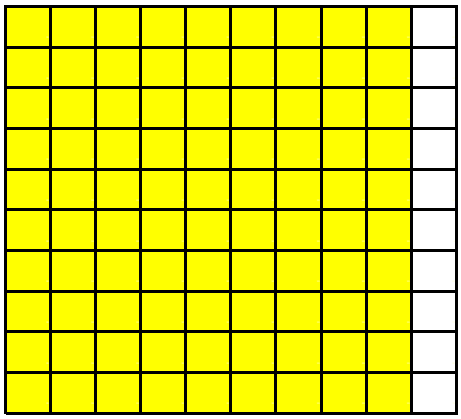

Card N

Card N	answer	=	%

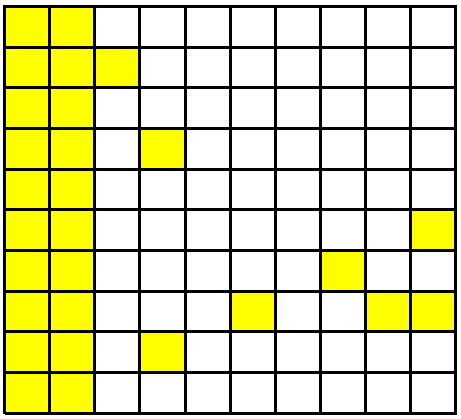

Card O

Card O	answer	=	%

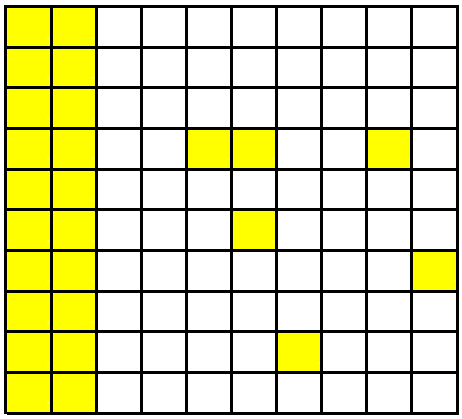

Card P

Card P	answer	=	%

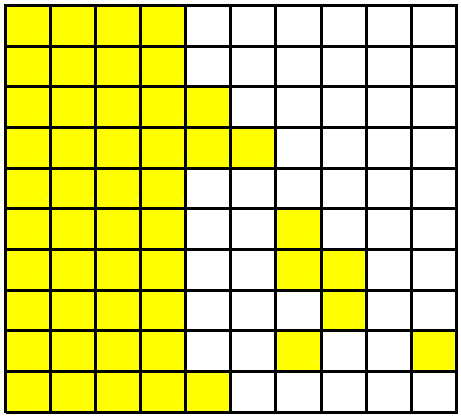

Card Q

Card Q	answer	=	%

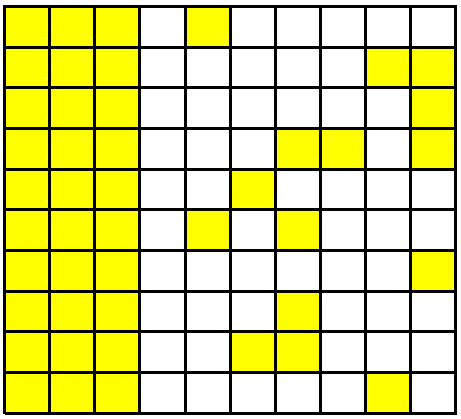

Card R

Card R	answer	=	%

SOLUTIONS

Give the percentage of each grid that is shaded yellow. Date: Name:

Give the percentage of each grid that is shaded yellow. *http://www.learnersgrid.com*

Card J

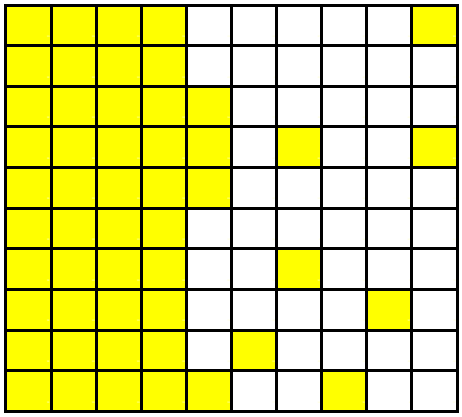

Card J	answer =	55 %

Card K

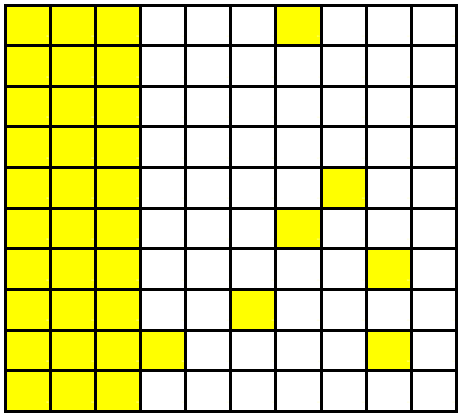

Card K	answer =	44 %

Card L

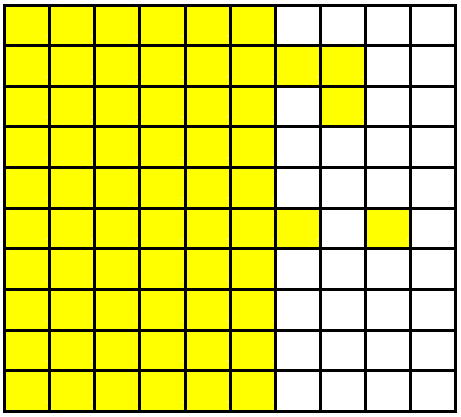

Card L	answer =	67 %

Card M

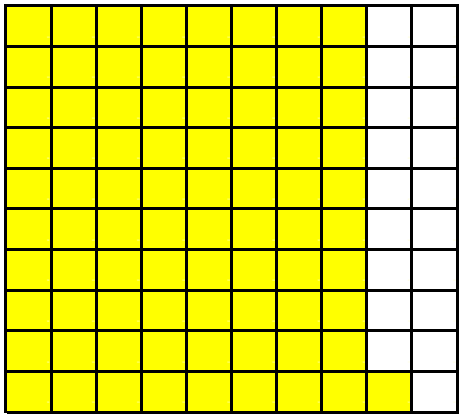

Card M	answer =	82 %

Card N

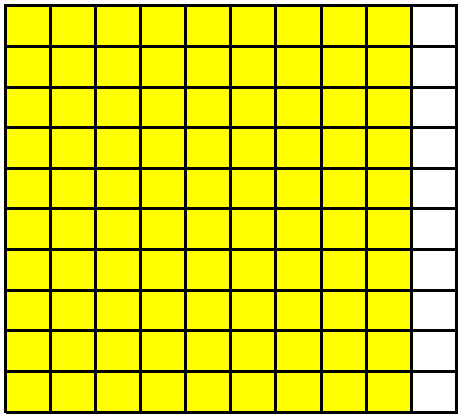

Card N	answer =	92 %

Card O

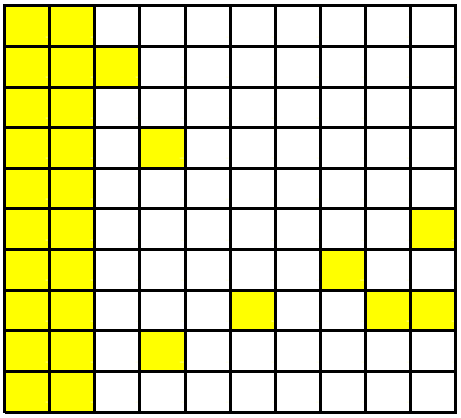

Card O	answer =	33 %

Card P

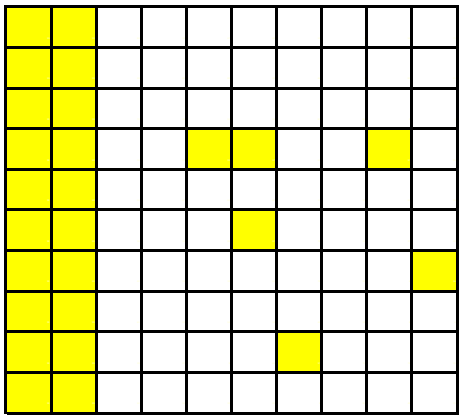

Card P	answer =	37 %

Card Q

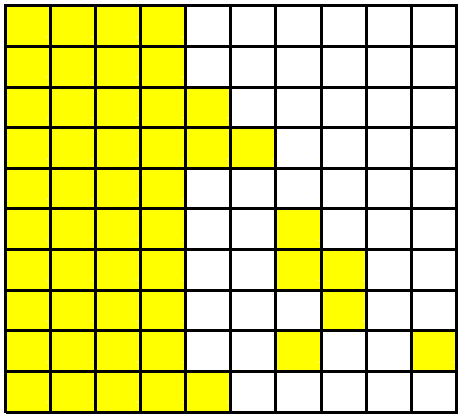

Card Q	answer =	55 %

Card R

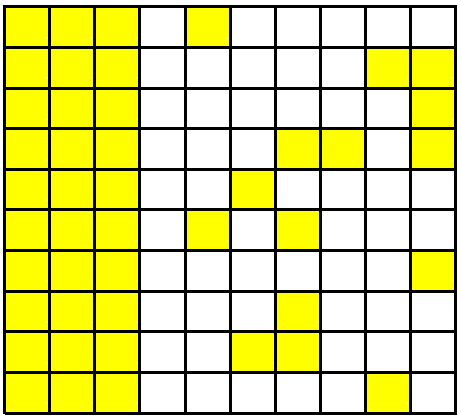

Card R	answer =	51 %