Give the percentage of each grid that is shaded yellow. Date: Name:

Give the percentage of each grid that is shaded yellow. *http://www.learnersgrid.com*

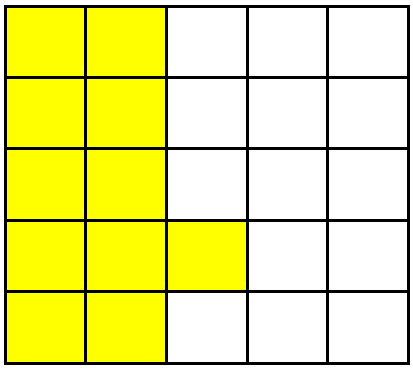

Card S

Card S	answer =	%

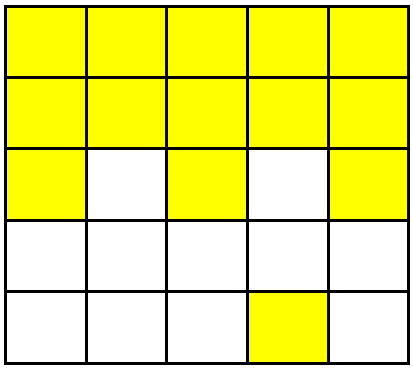

Card T

Card S	answer =	%

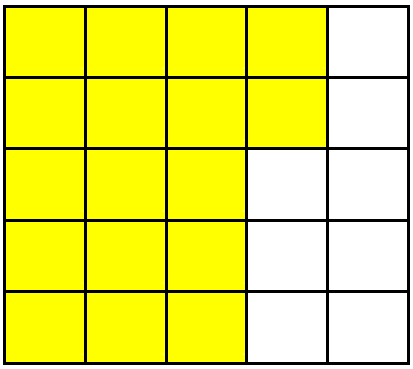

Card U

Card S	answer =	%

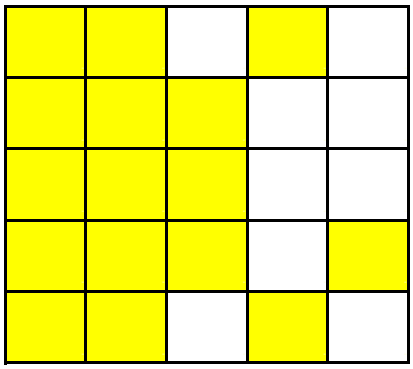

Card V

Card V	answer =	%

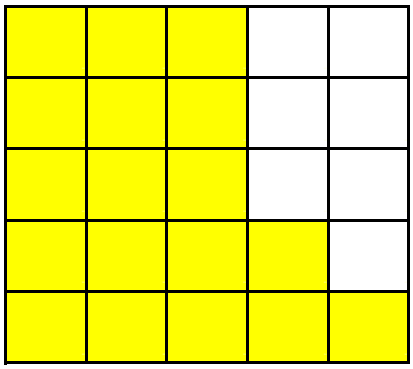

Card W

Card W	answer =	%

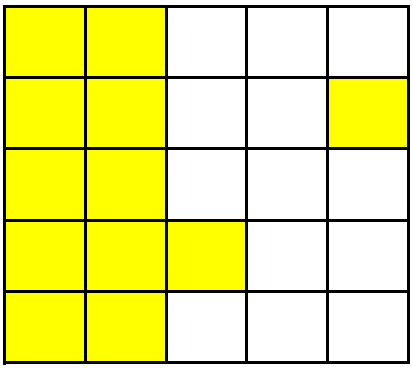

Card X

Card X	answer =	%

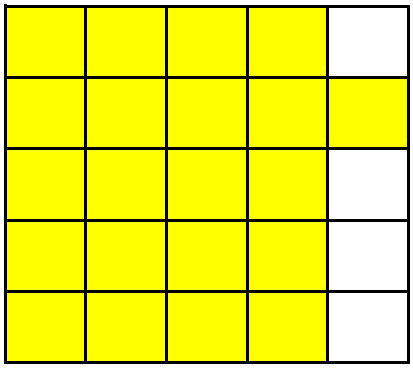

Card Y

Card Y	answer =	%

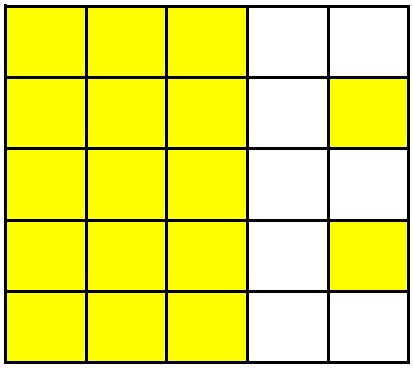

Card Z

Card Z	answer =	%

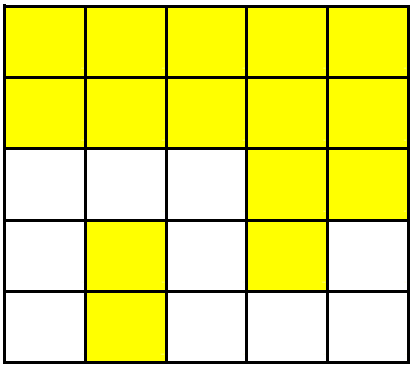

Card AA

Card AA	answer =	%

SOLUTIONS

Give the percentage of each grid that is shaded yellow. Date: Name:

Give the percentage of each grid that is shaded yellow. *http://www.learnersgrid.com*

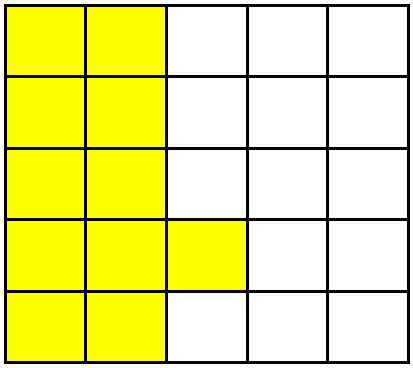

Card S

Card S	answer	=	44 %

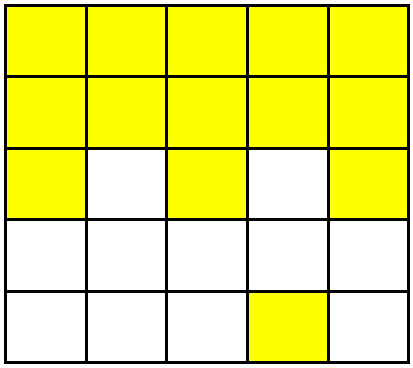

Card T

Card S	answer	=	56 %

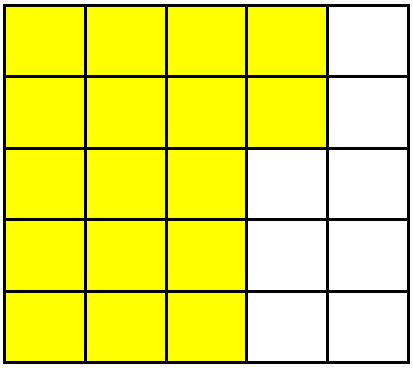

Card U

Card S	answer	=	68 %

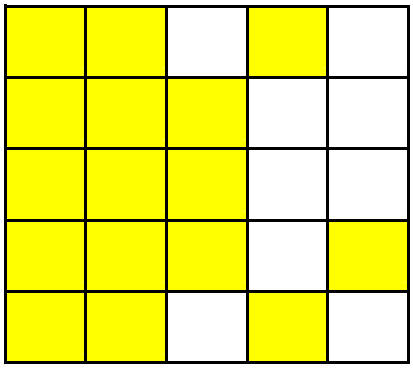

Card V

Card V	answer	=	64 %

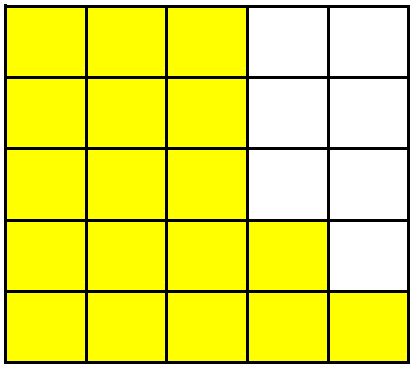

Card W

Card W	answer	=	72 %

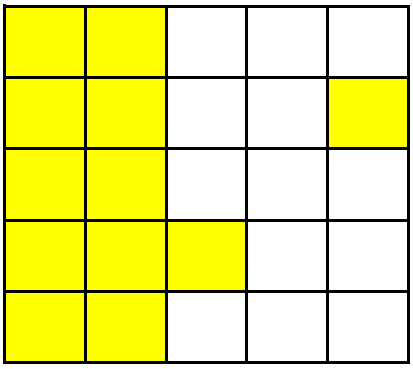

Card X

Card X	answer	=	48 %

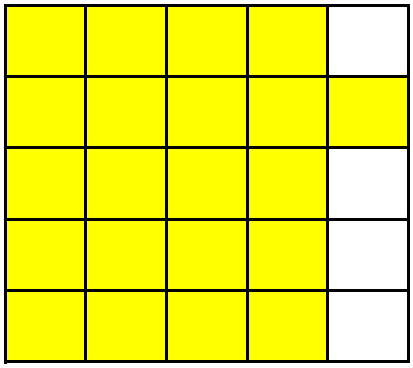

Card Y

Card Y	answer	=	84 %

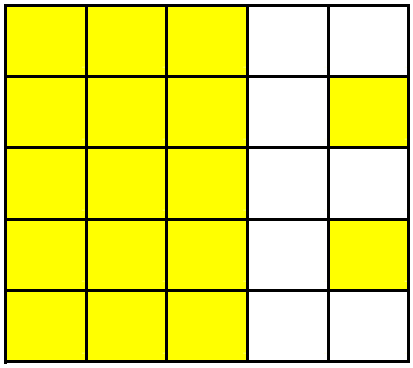

Card Z

Card Z	answer	=	68 %

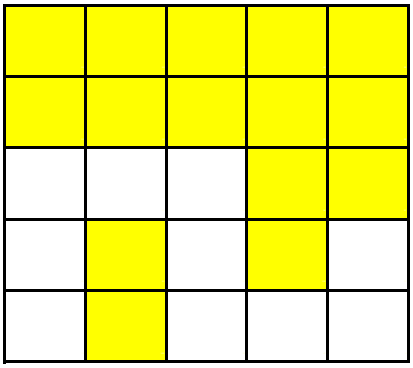

Card AA

Card AA	answer	=	60 %