Isometric, Plan, and Elevation Drawings: Draw the given 3D shape on isometric paper and give the elevations.

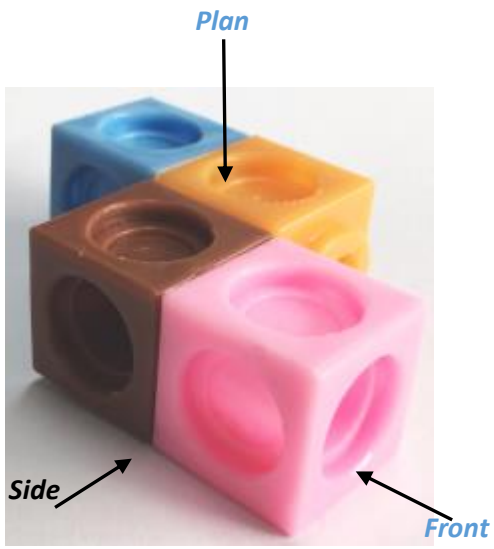

Plan

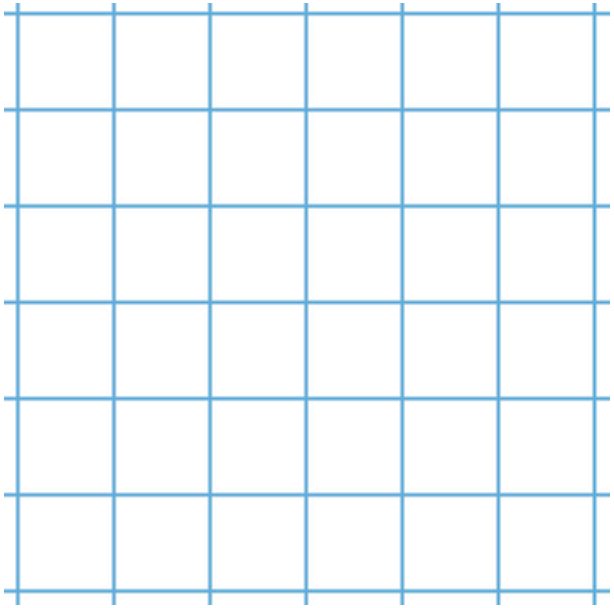

Isometric Drawing

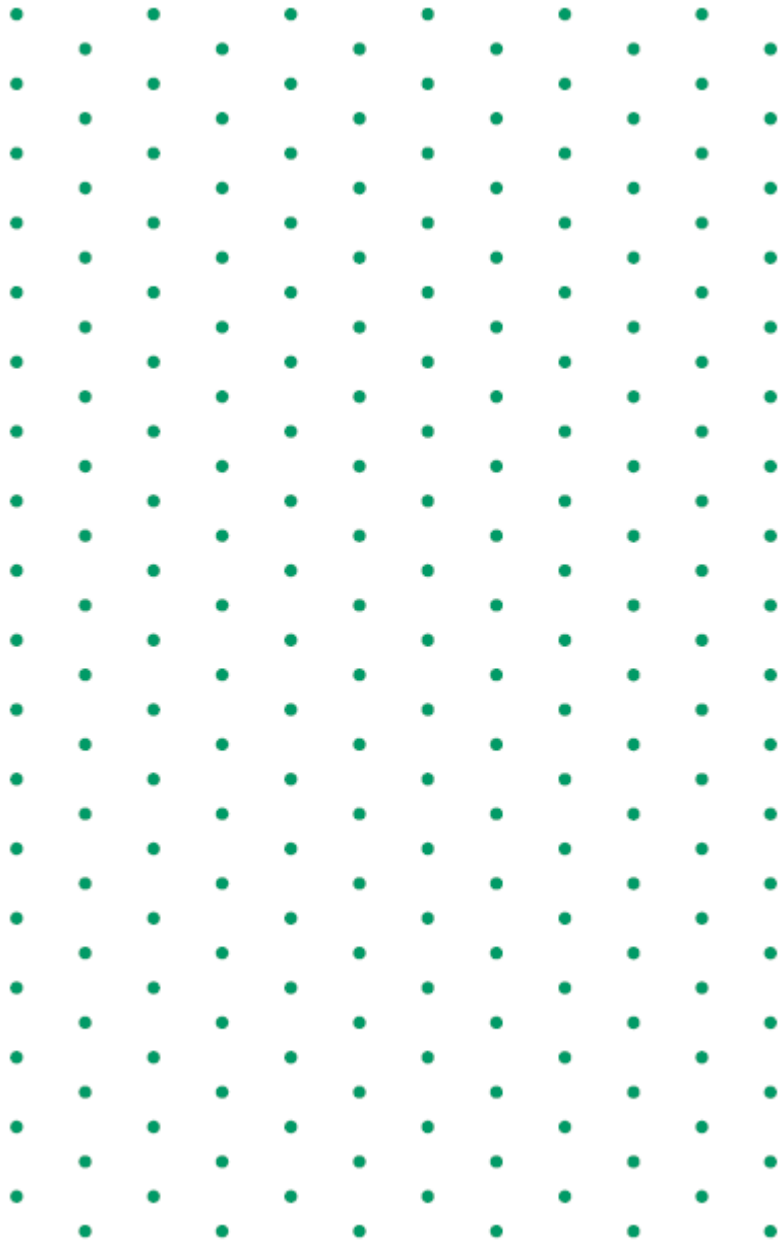

Side Elevation

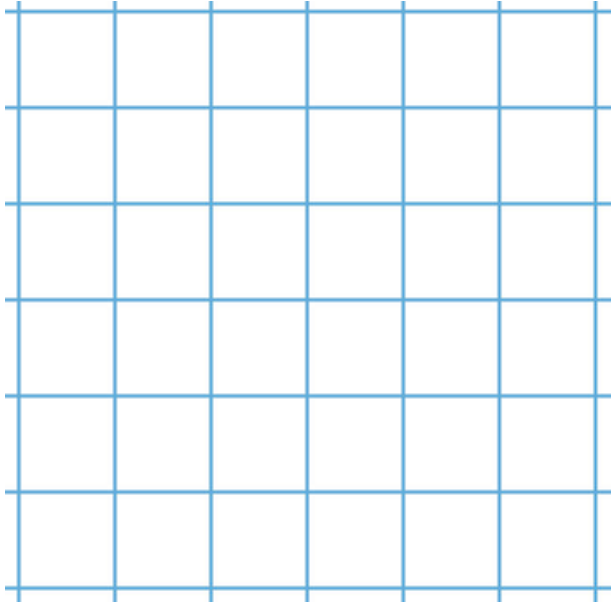

Front Elevation

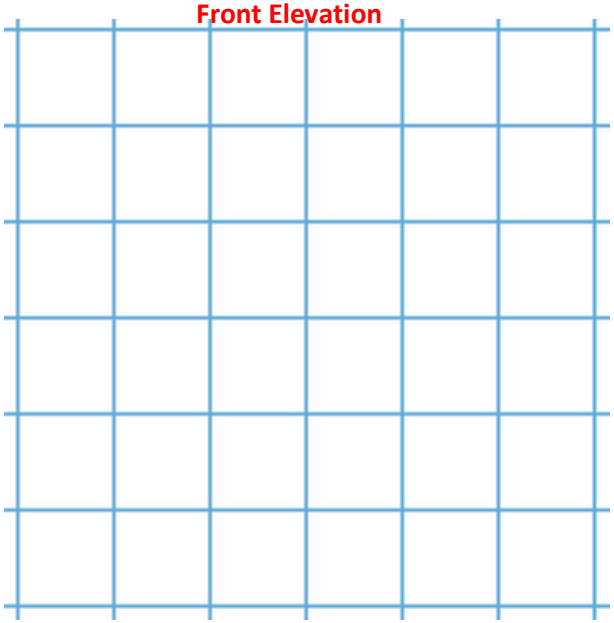

SOLUTIONS

Isometric, Plan, and Elevation Drawings: Draw the given 3D shape on isometric paper and give the elevations.

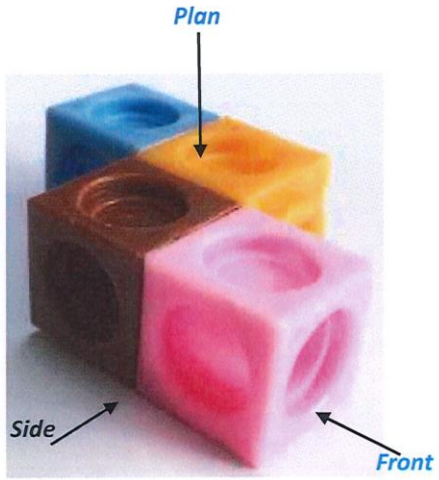

Plan

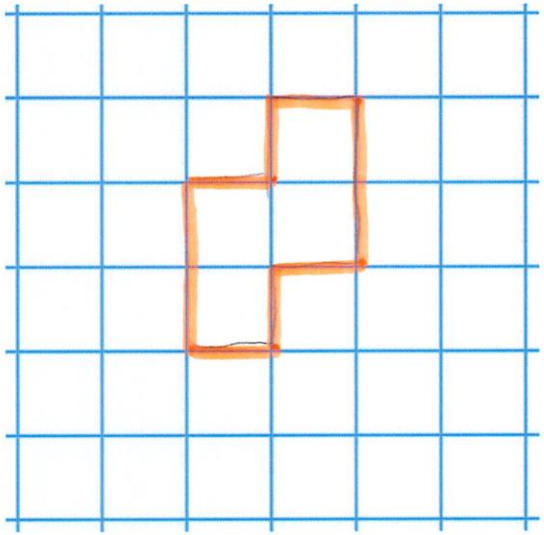

Isometric Drawing

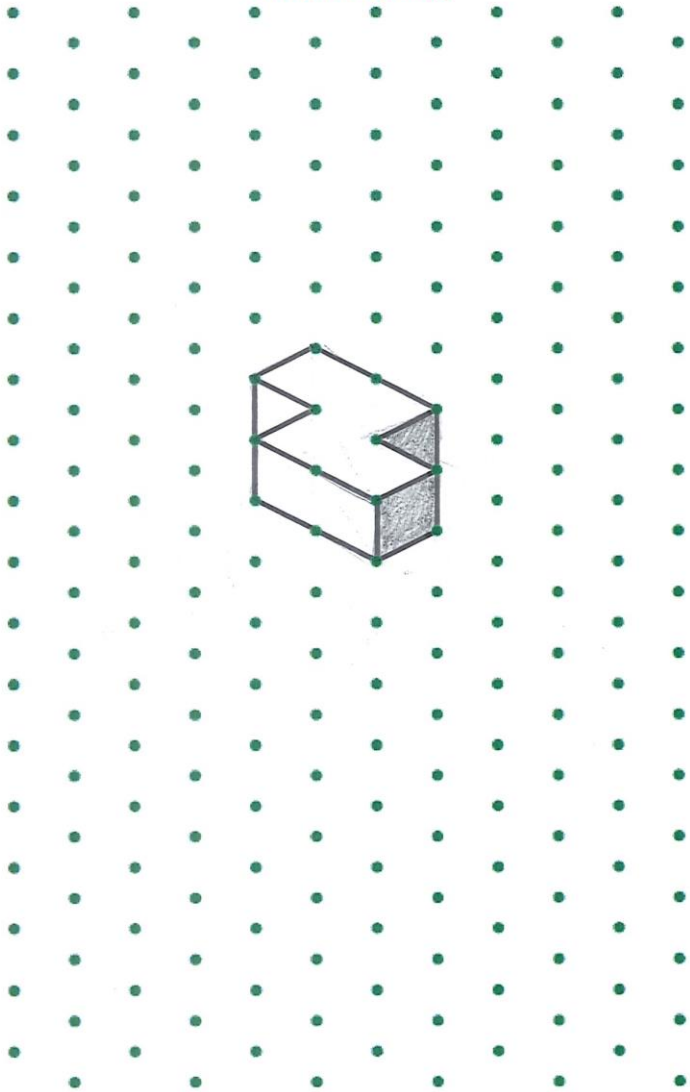

Side Elevation

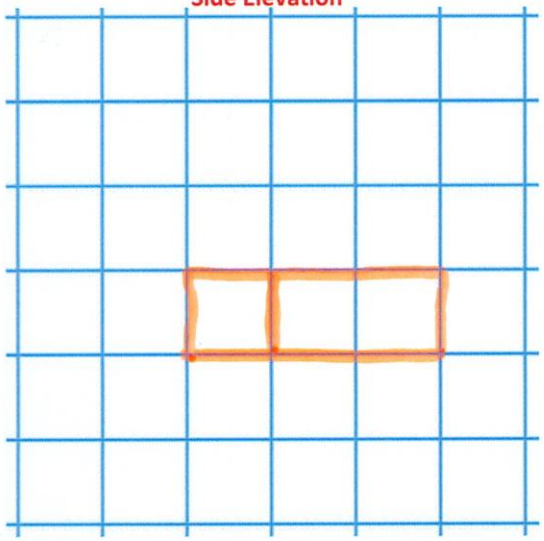

Front Elevation

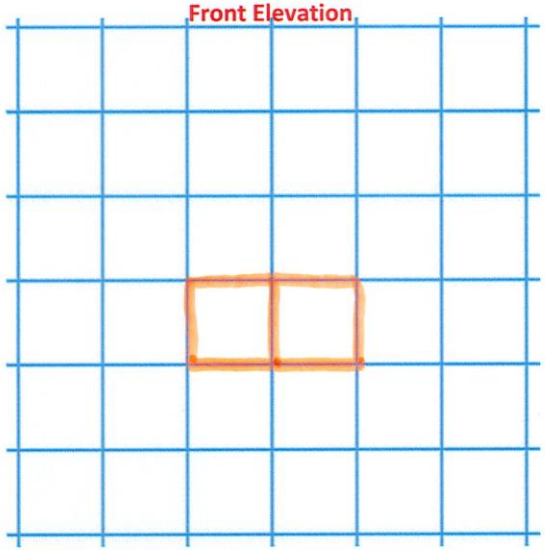